Exercice complémentaire - Séquence 24 pages 36-37

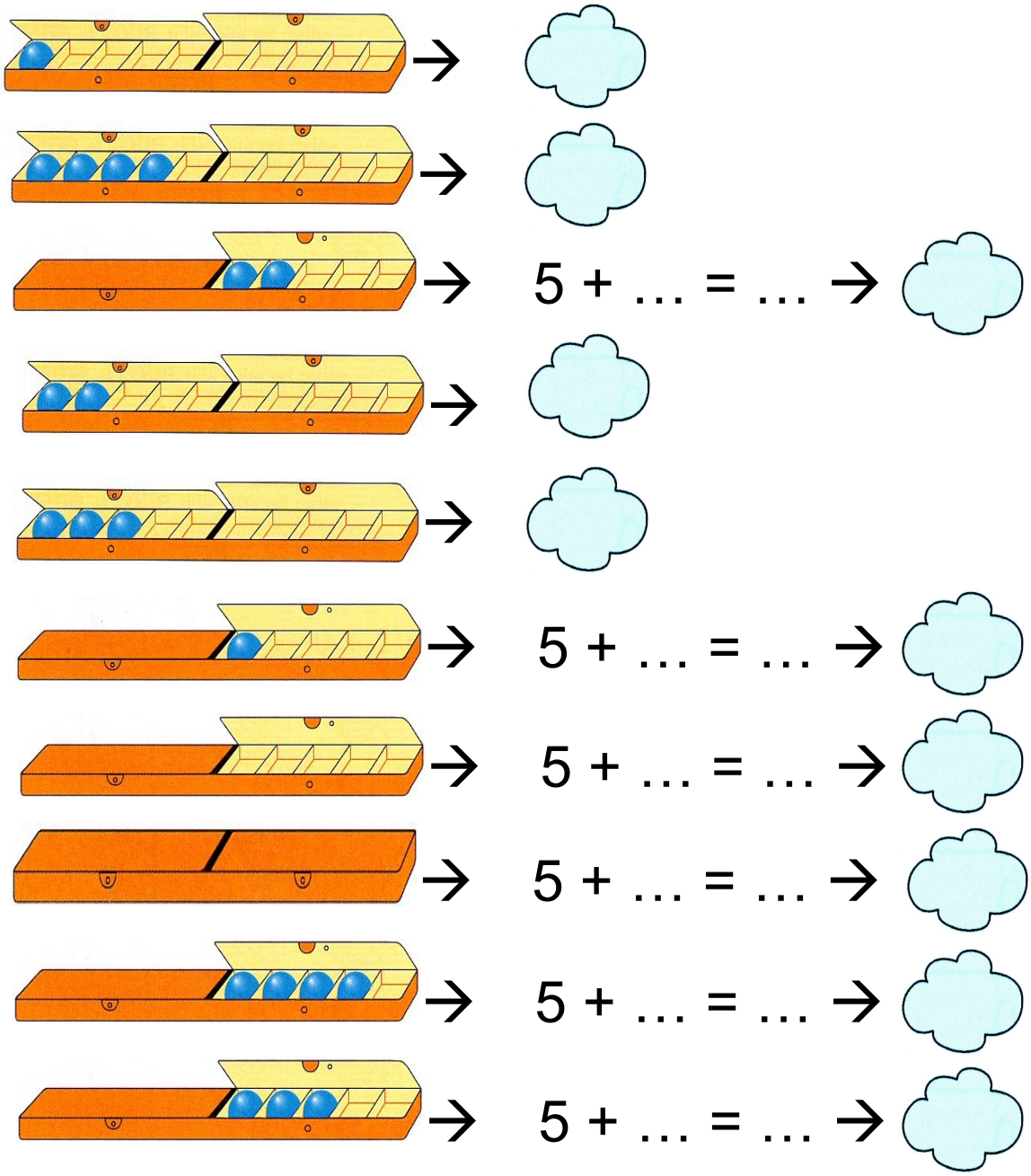