Exercice complémentaire pages 96-97

Calcule (dessine les boites et les billes si besoin) :

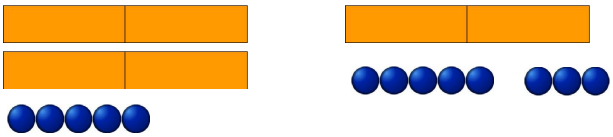	25 + 18 = ...

✂.....

Exercice complémentaire pages 96-97

Calcule (dessine les boites et les billes si besoin) :

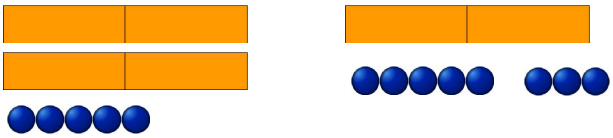	25 + 18 = ...